Units of weight – grams & kilograms

Grade 2 Measurement Worksheet

Match the proper unit of measurement with the objects by drawing lines from the object to the unit.

A tennis ball

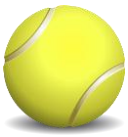

A dog

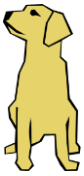

An apple

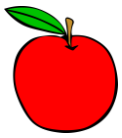

A man

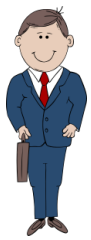

GRAMS

KILOGRAMS

A toy car

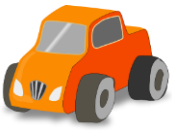

A spoon

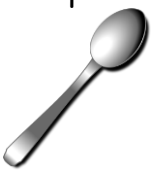

A full box

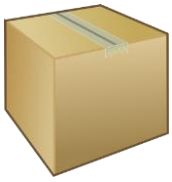

A desk

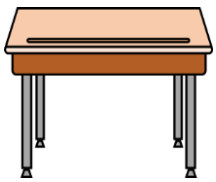

Note: We measure lighter objects (like pencils) in grams and heavier objects (like a printer) in kilograms.

© www.k5learning.com

Answers

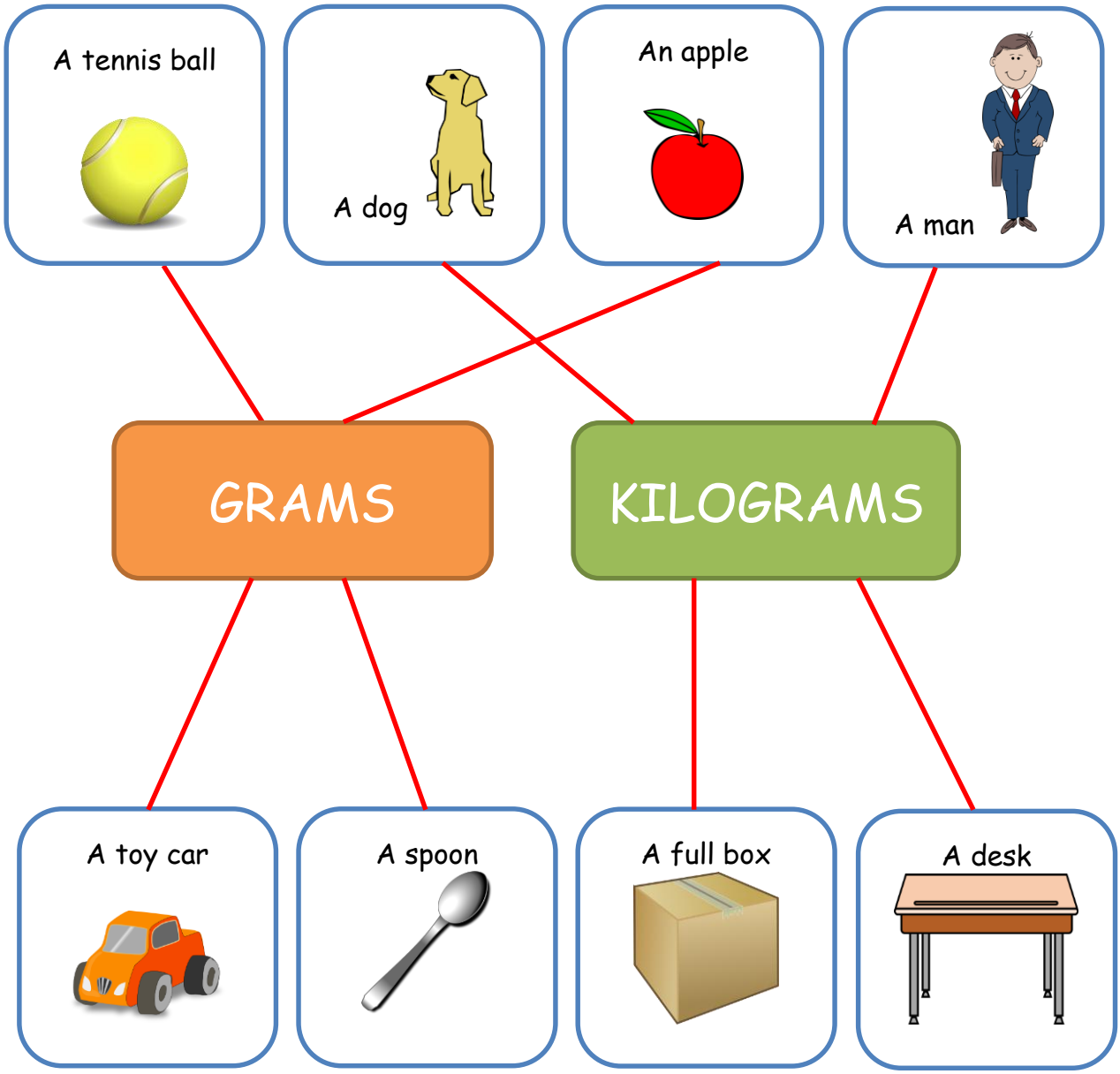

© www.k5learning.com